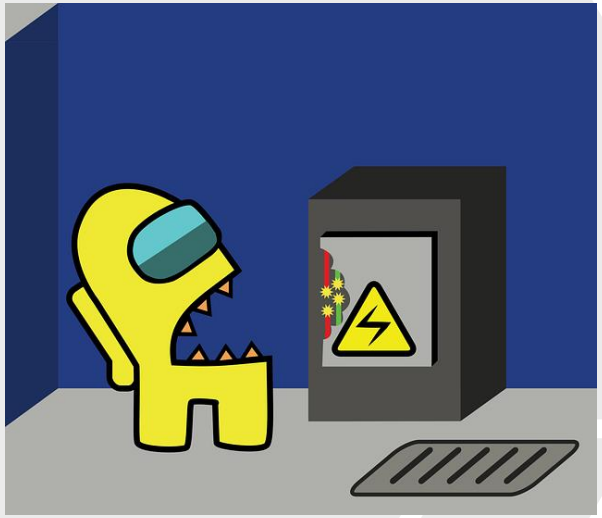

INICIO DE LA PRUEBA

CC BY SA

VENUS ELENA
GONZALO PICAZO

RETO 3

Coloca estos números (1,2,4,5,6) para que **todas las líneas sumen 11**.

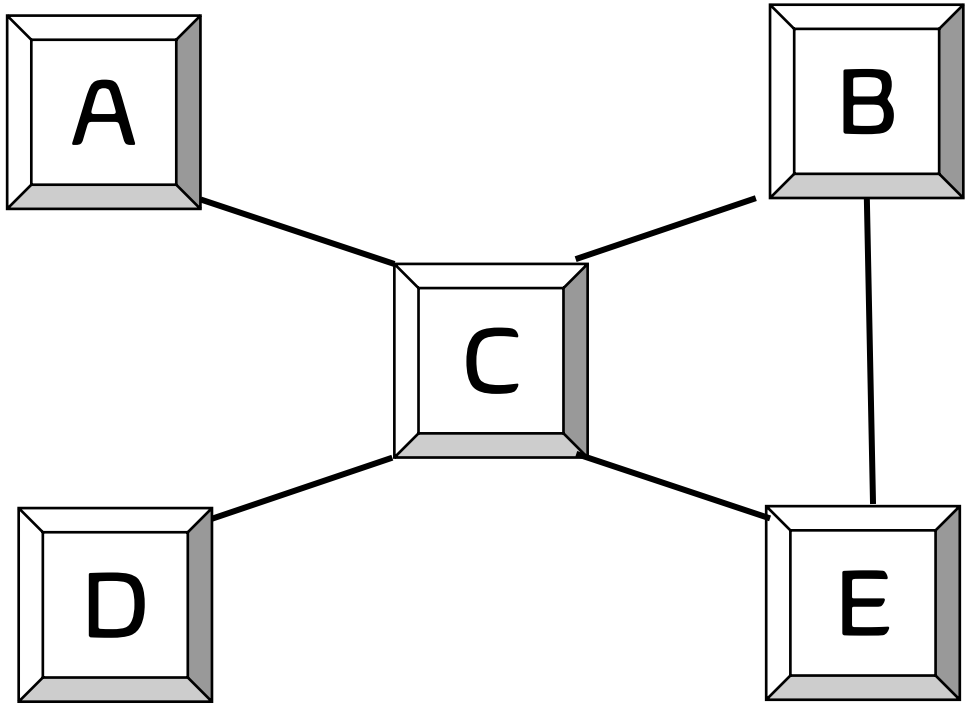

Introduce los números en orden: ABCDE

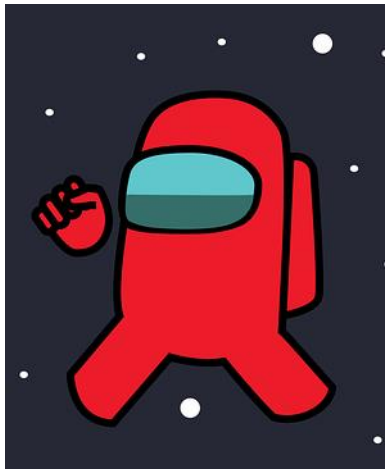

RETO 4

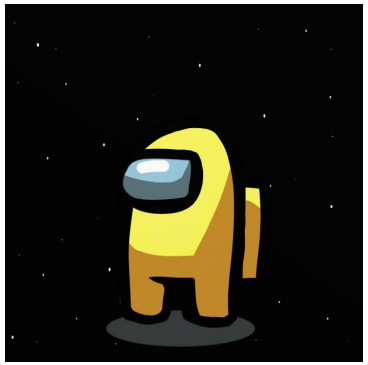

¿Cuánto vale el número "X"?

7	35	5
8	56	8
10	"X"	9

Una vez calculado dirigíos a las columnas con la palabra AMONG US

RETO 4

AMAZING= seventy

MAGICAL=ninety

ORIGINIAL=eighty

NATURALO=one hundred

GREAT= seventy-five

UNIQUE= sixty

SUPERB=eighty-five

RETO 5

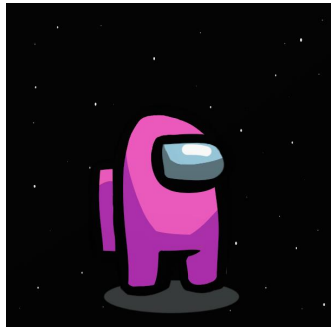

Coloca los signos de suma, +, sin desordenar los dígitos para que sumen 100.

1 2 3 4 5 6 7

+ + + +

RETO 5

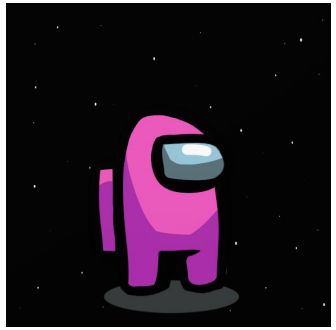

1 2 3 4 5 6 7

+ + + +

RETO 5 INTRUCCIONES

JAUJtXiBlPiPzDaDYJlWLoUMsFTdUYíXgYiDPtBNoKsGCYd

QeTlHA1THBQaUOlPGD7UR.LBFADVgBHrCúYpLBaLVlHoNs

MNFsZUiEnVPBcKLaADmEbJiHaFrUDVReNElGUGoZHrJdB

VeFnW.SRWSPóFlZoPGSSpXuZeDMdZeCsYACsEMuWPmRP

aArE.NIWNAiFDnCgSúKVnYMAQnTFúSQmSeDNrRAoZYJYe

CJsKVlmNaUDylLoHFrJXKAdVeHR6EOZJ.UDGSEWnKEOtM

JotYaVlALtZLiOUeYLnQEeXDCGqRuKeZTOsUuFEmOaFGrM

1O1O.

26

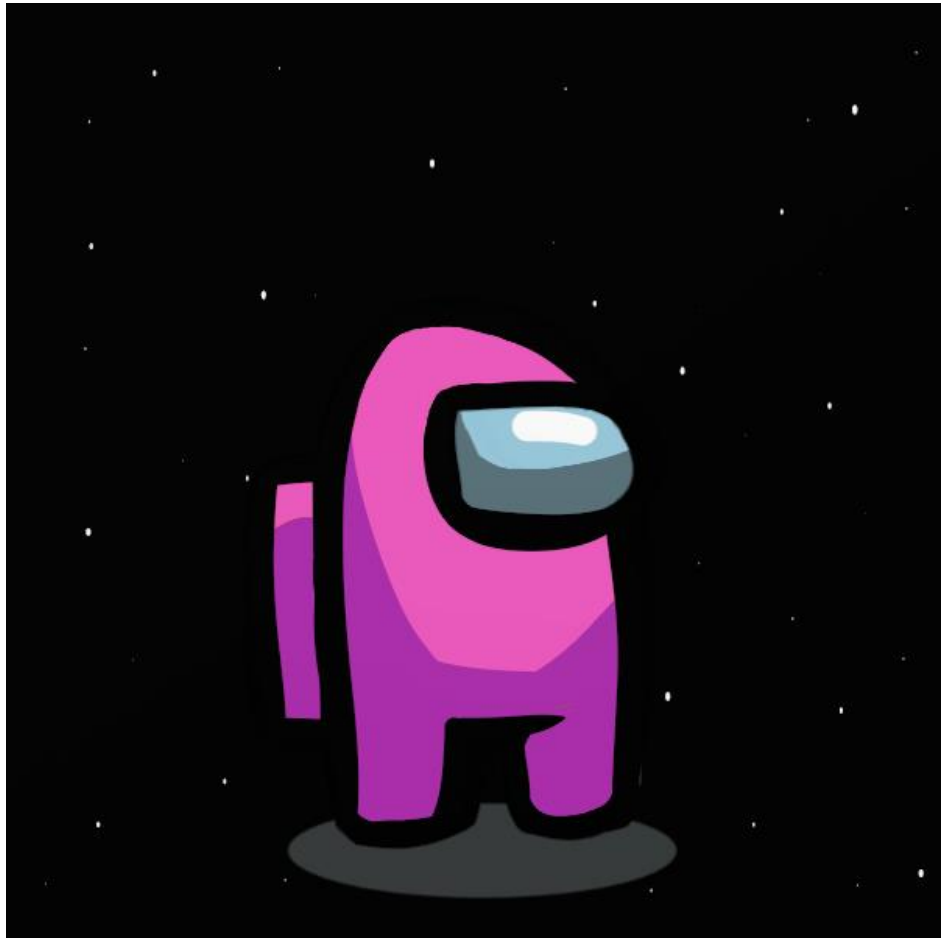

27

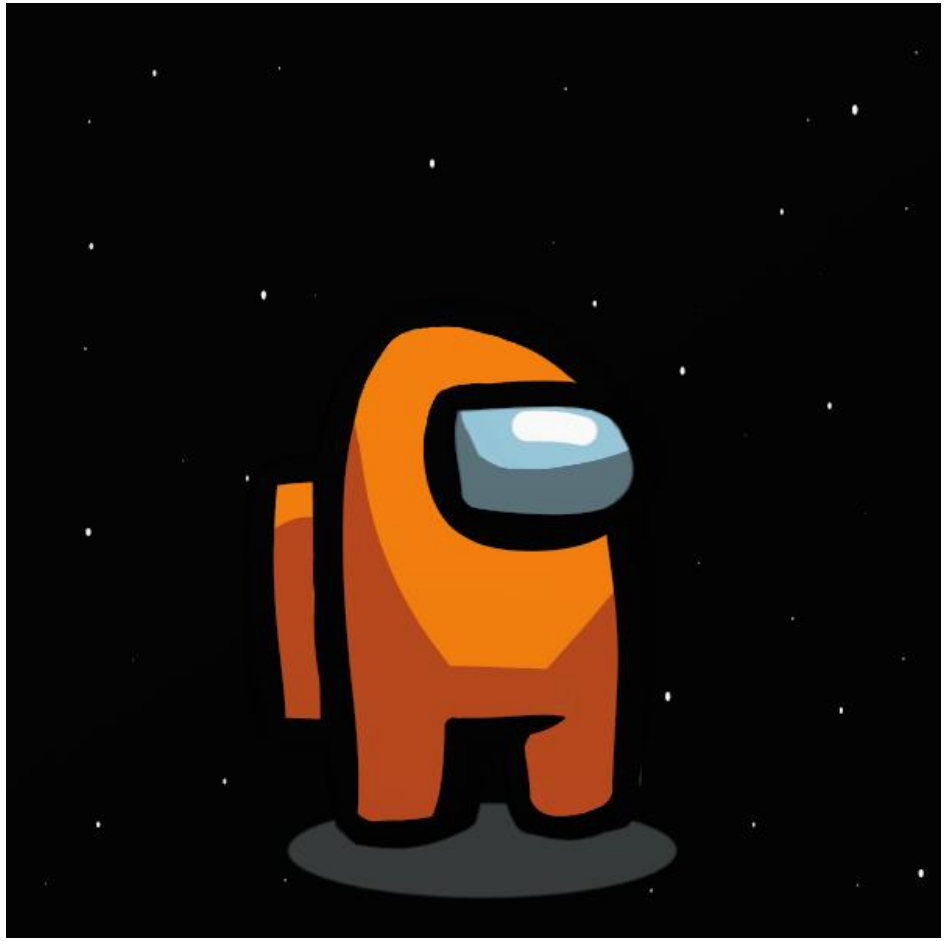

30

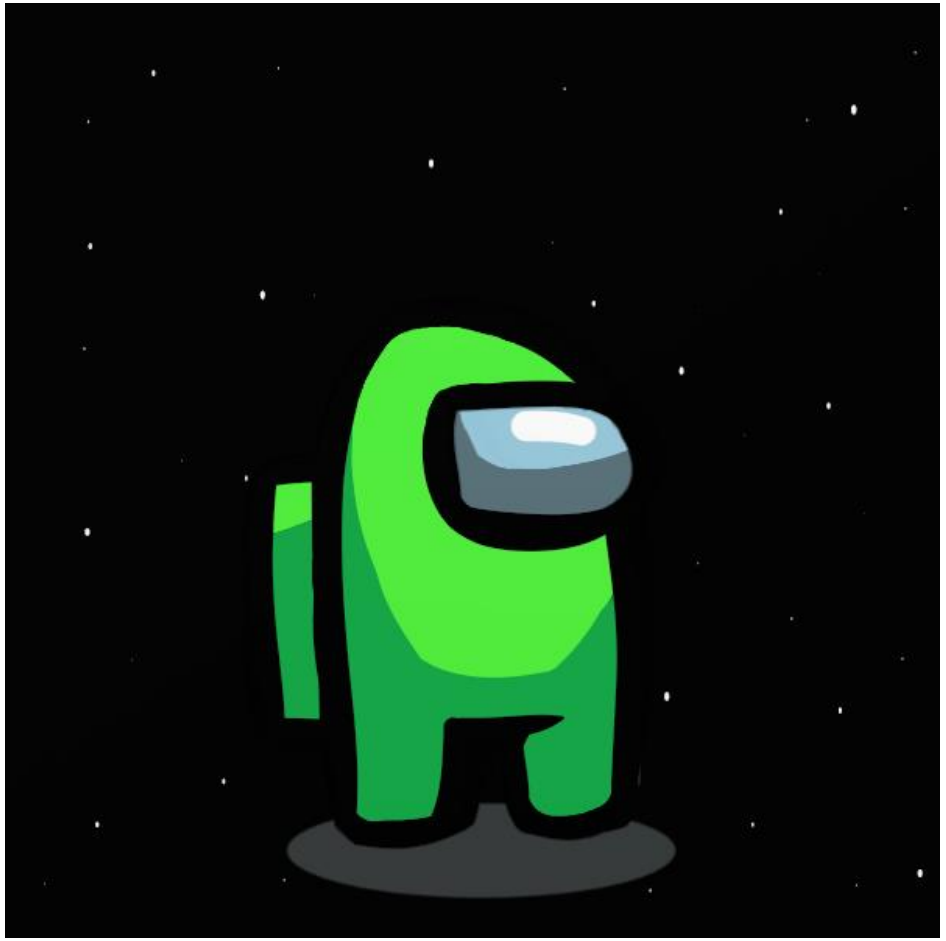

29

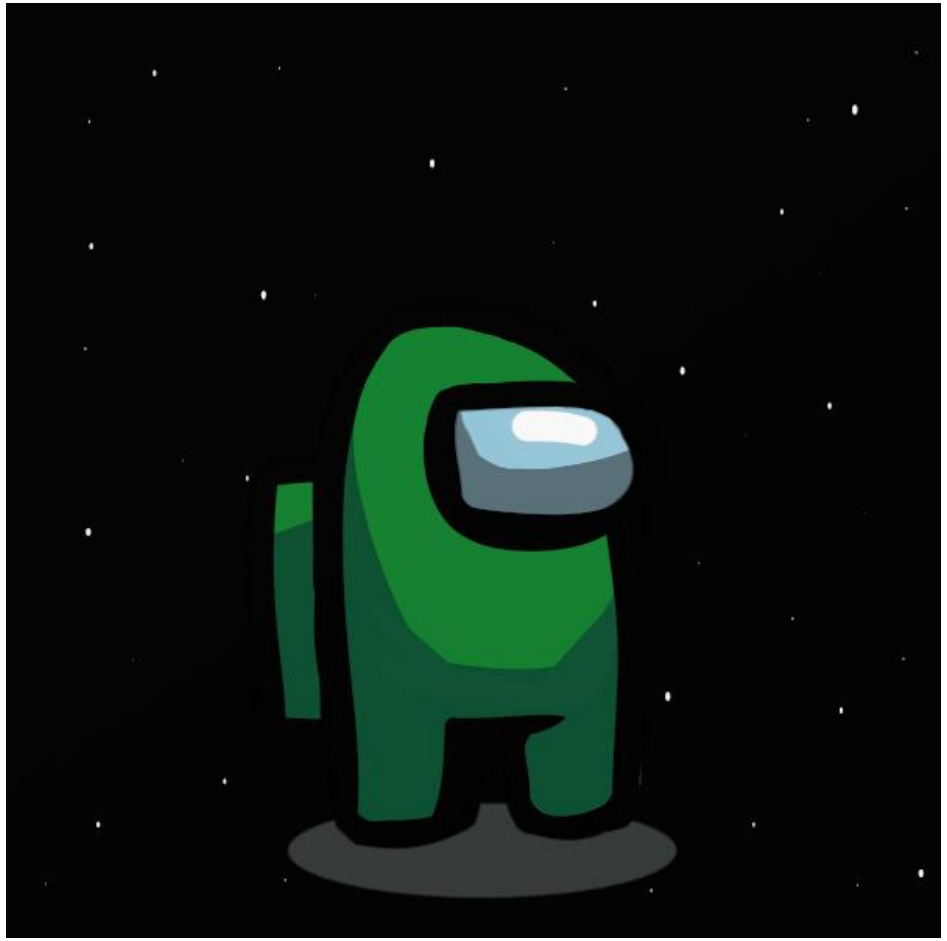

31

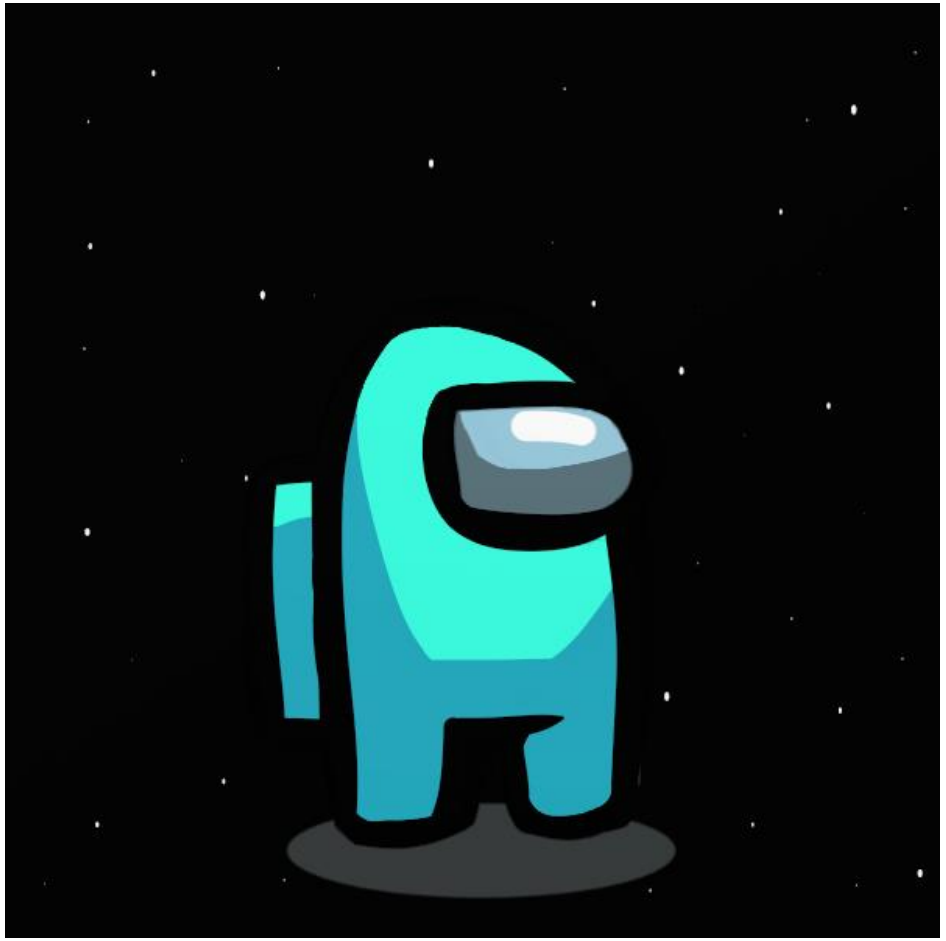

28

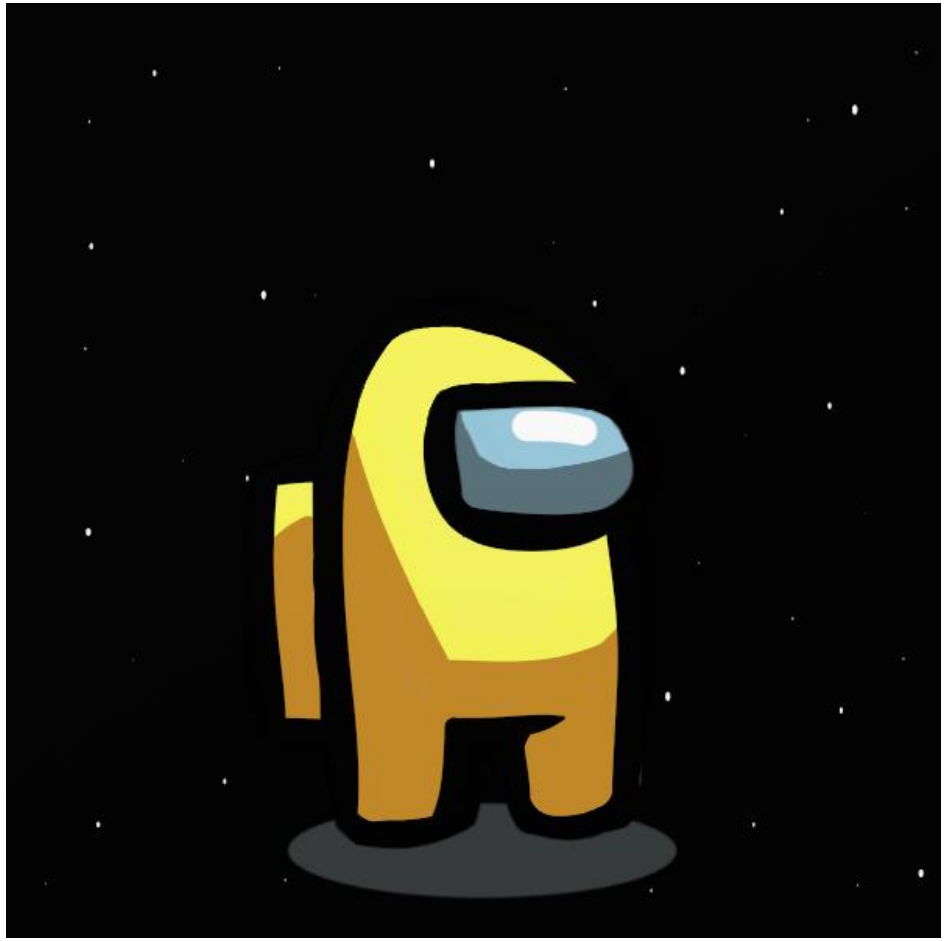

23

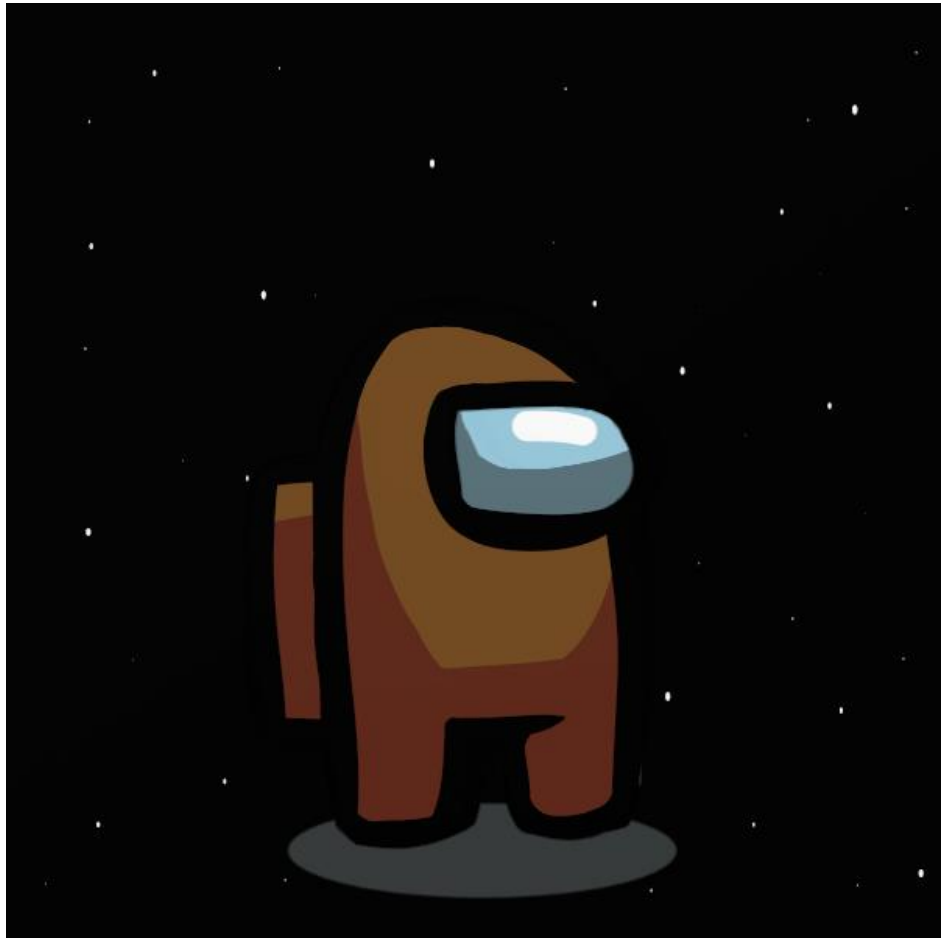

23

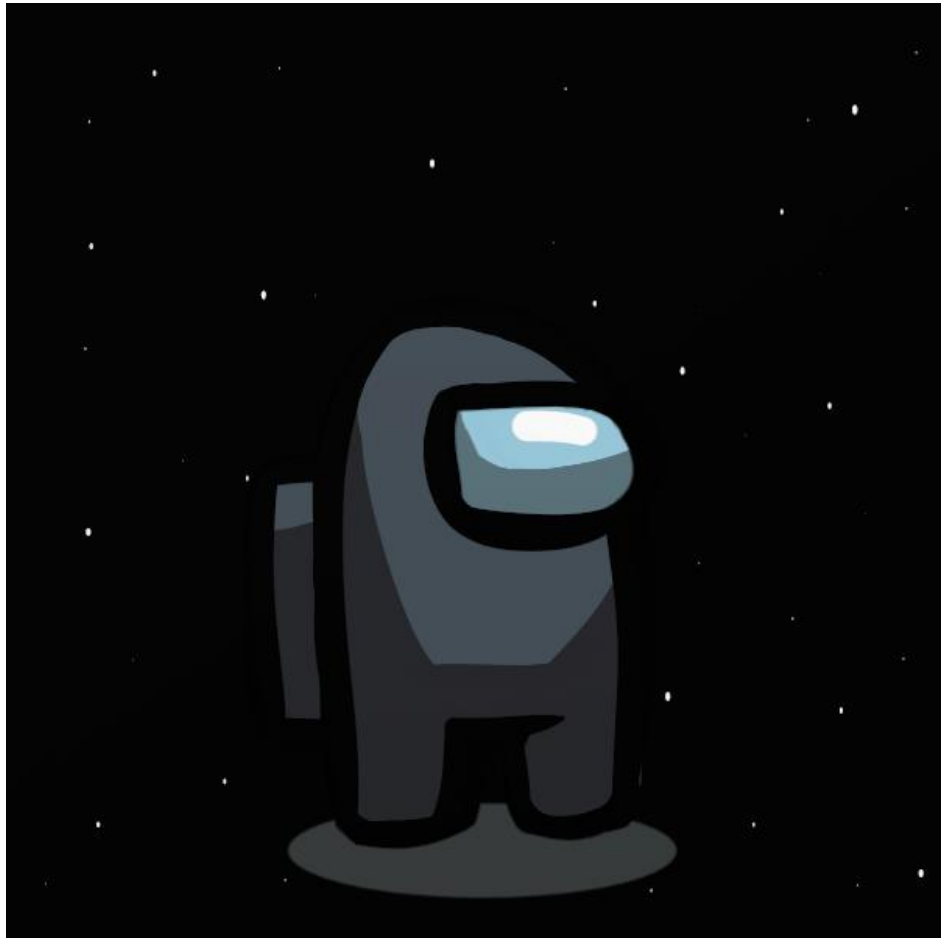

35

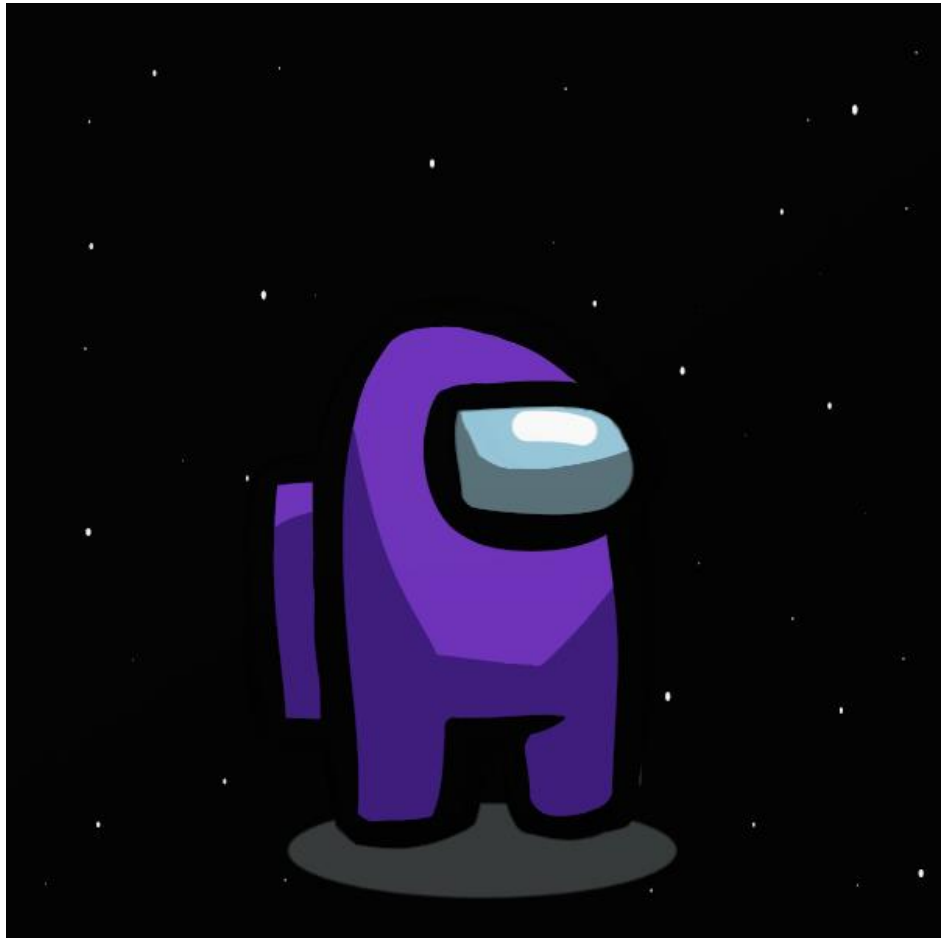

36

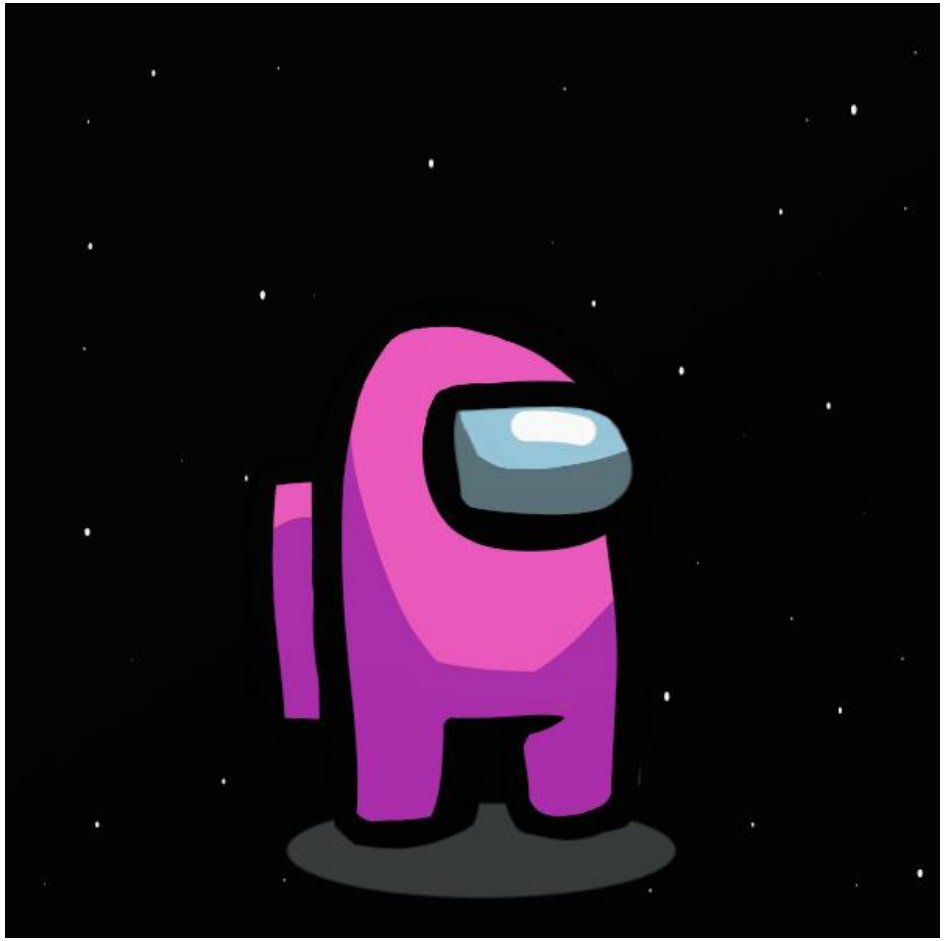

37

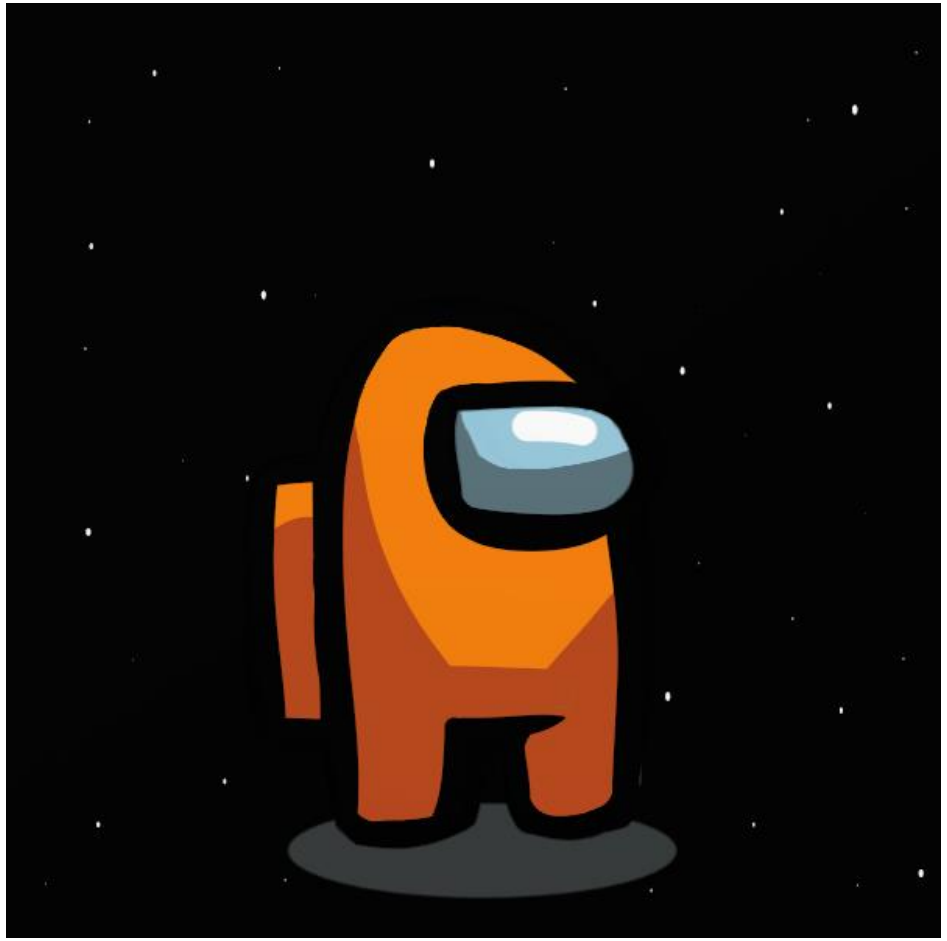

38

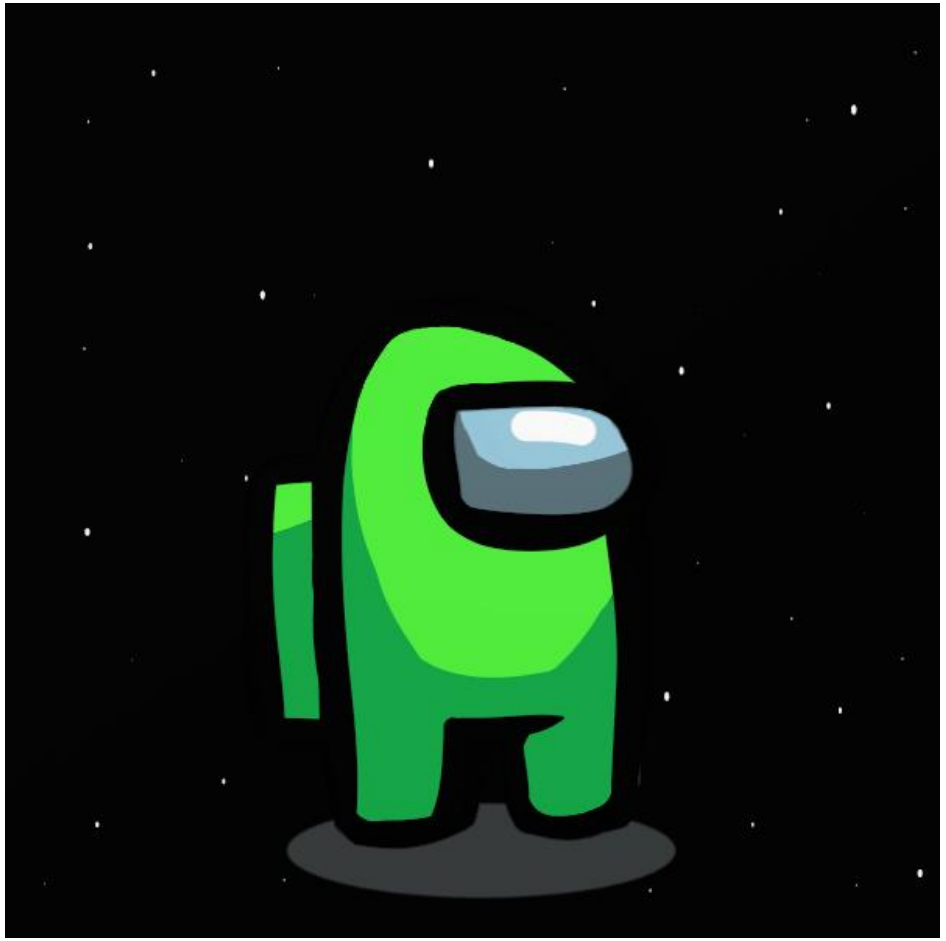

39

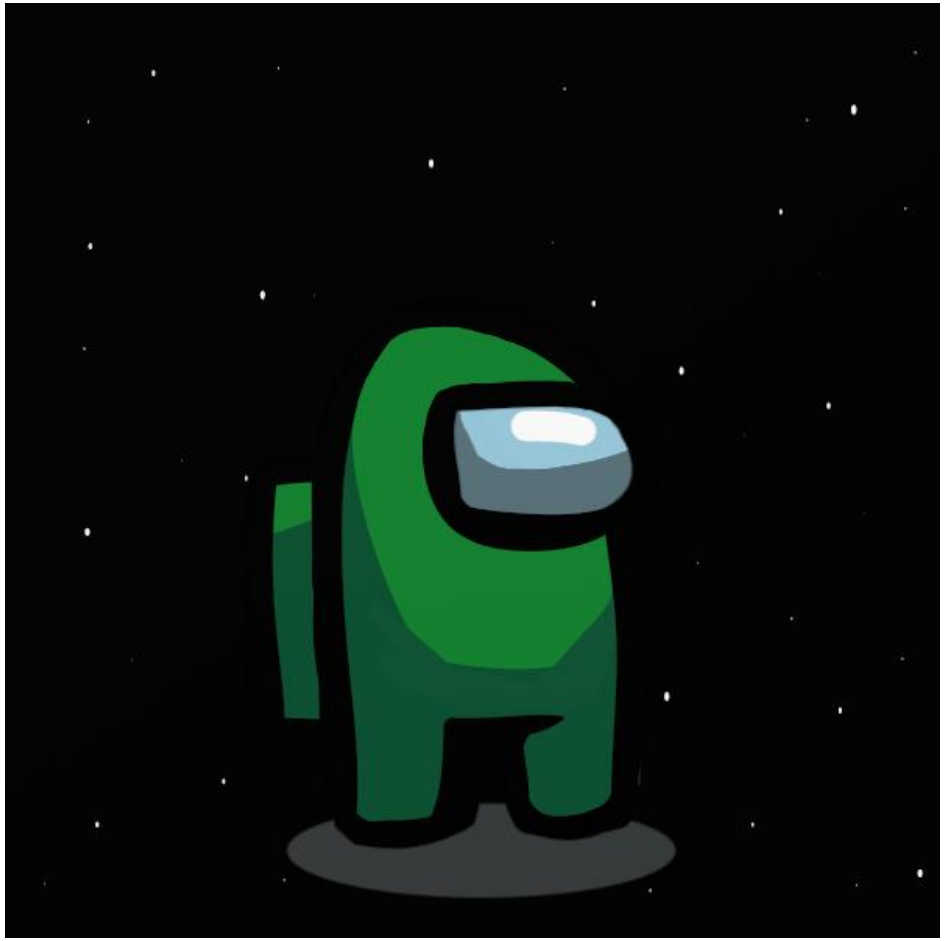

40

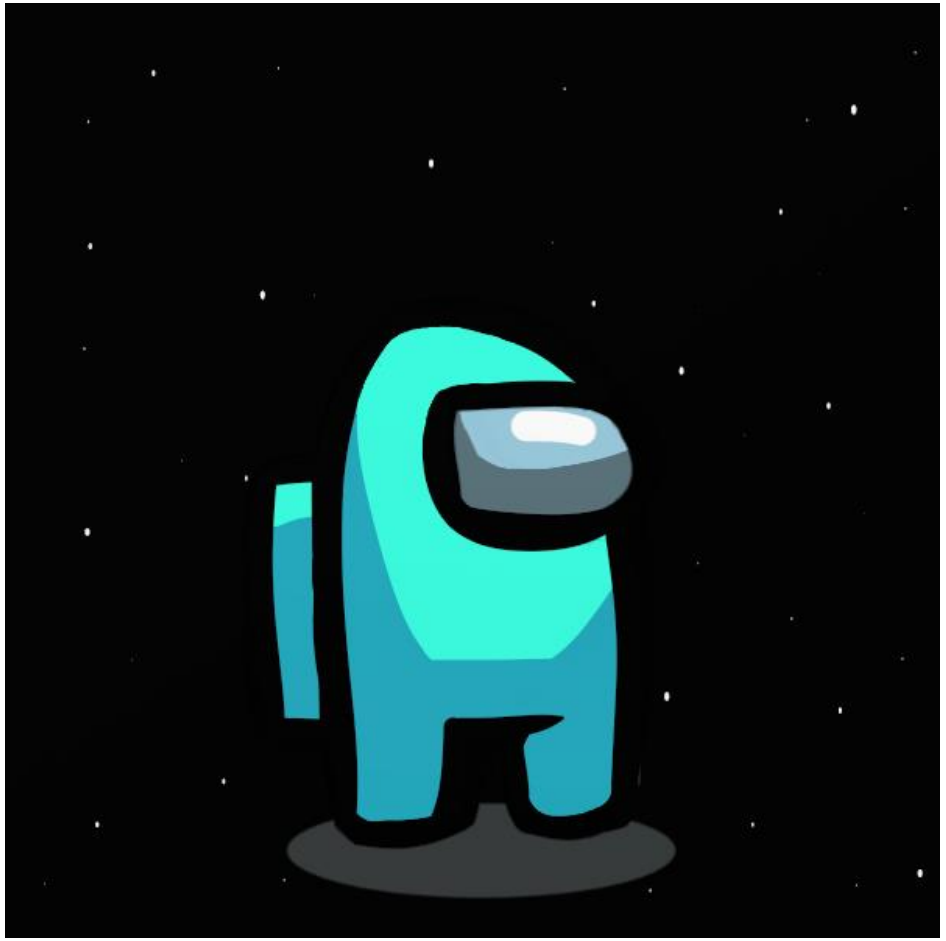

41

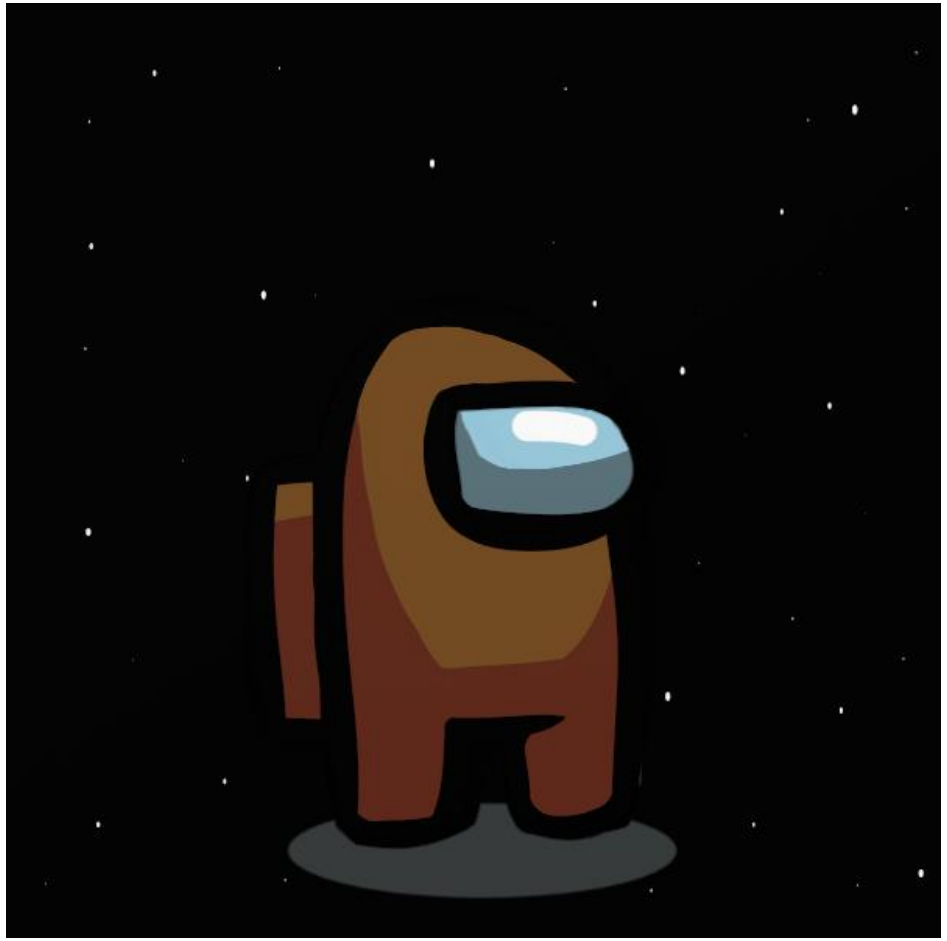

42

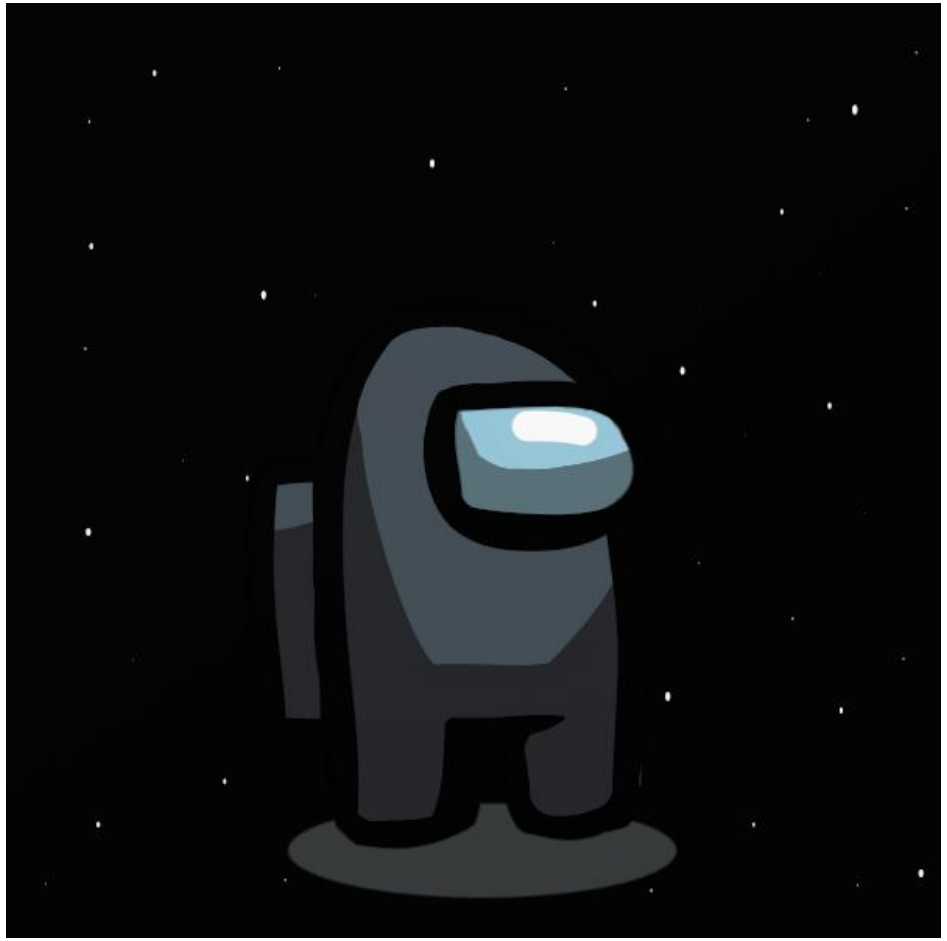

43

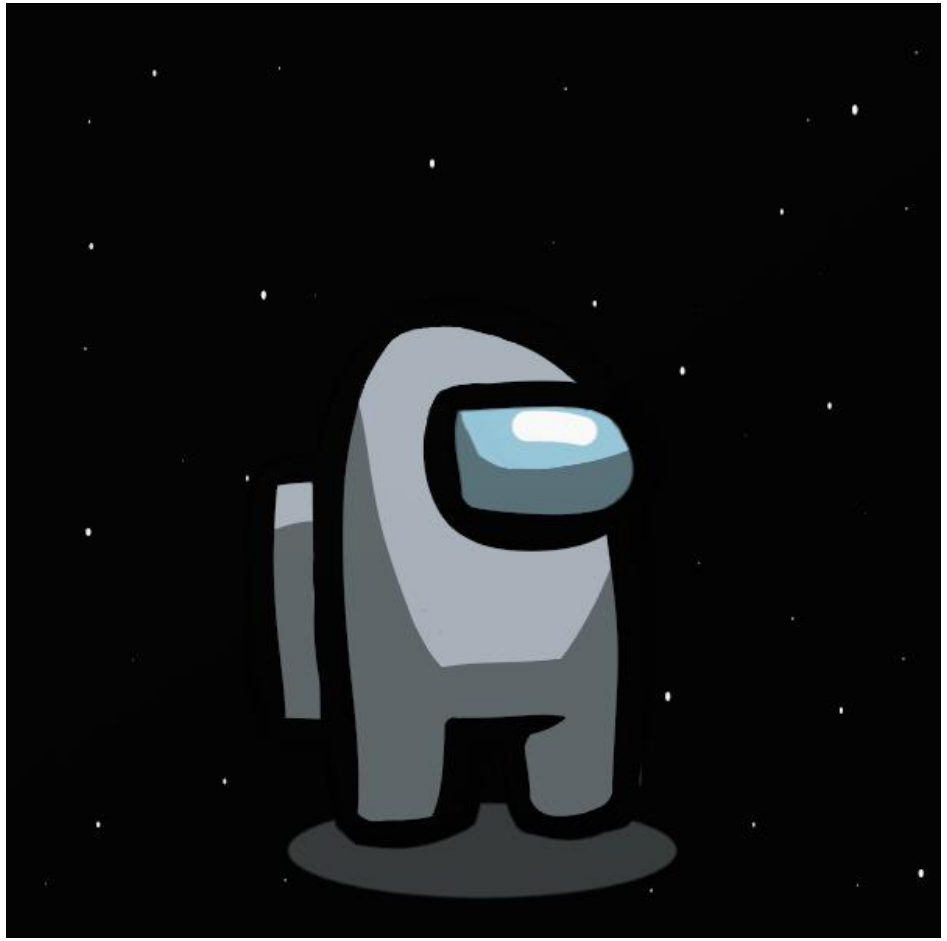

23

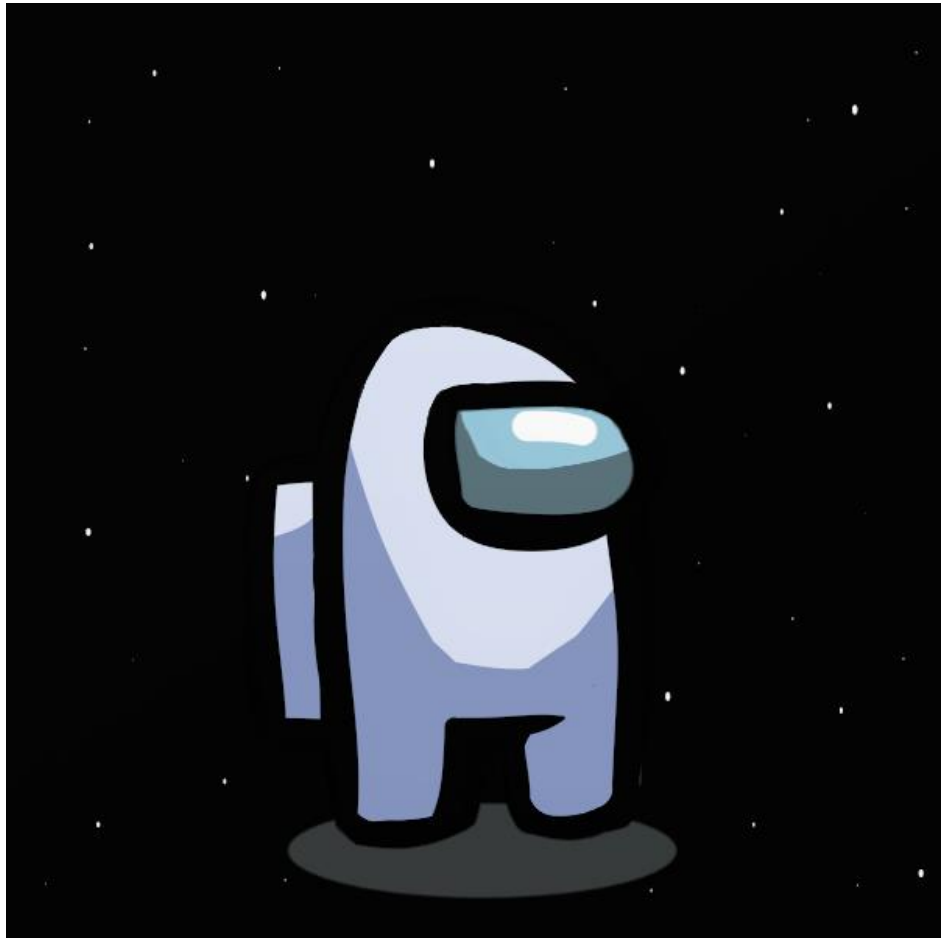

24

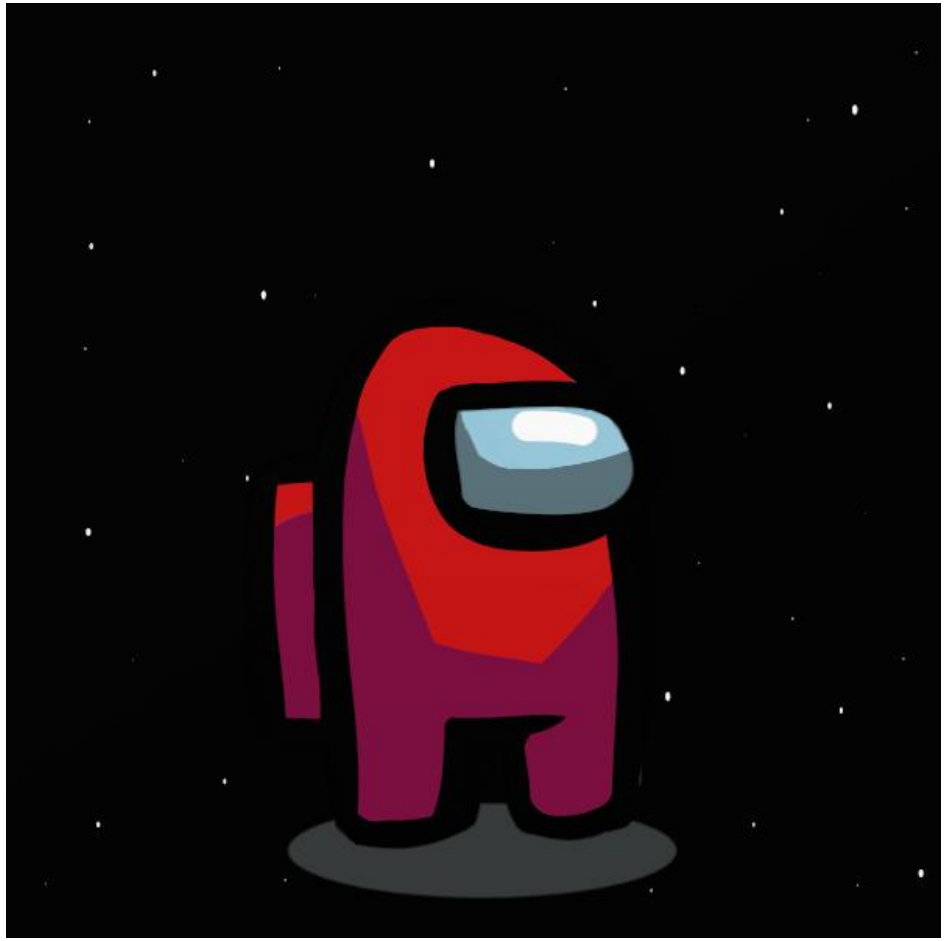

25

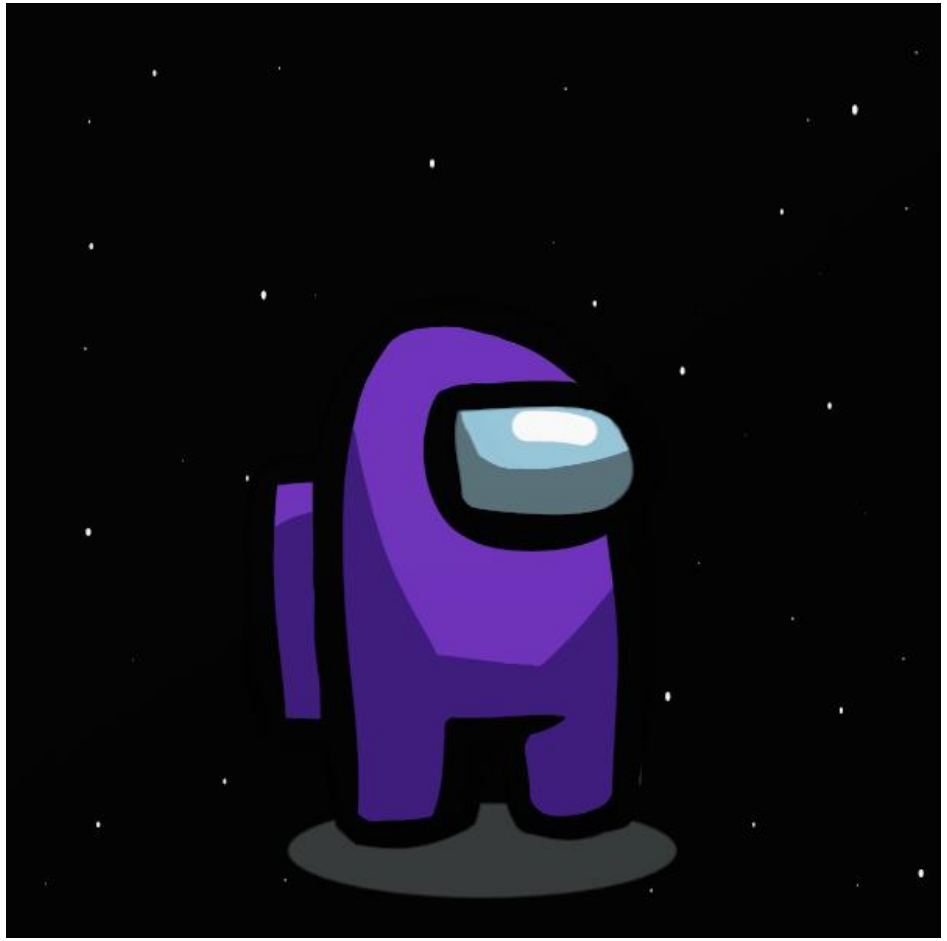

27

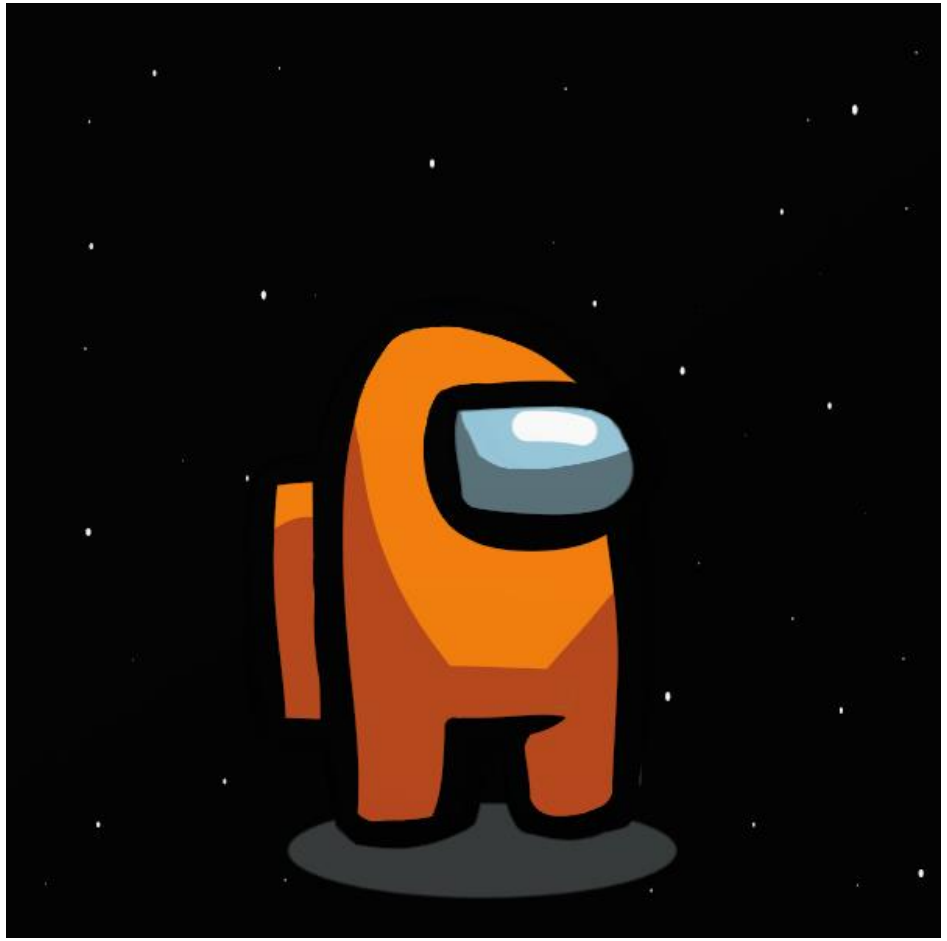

38

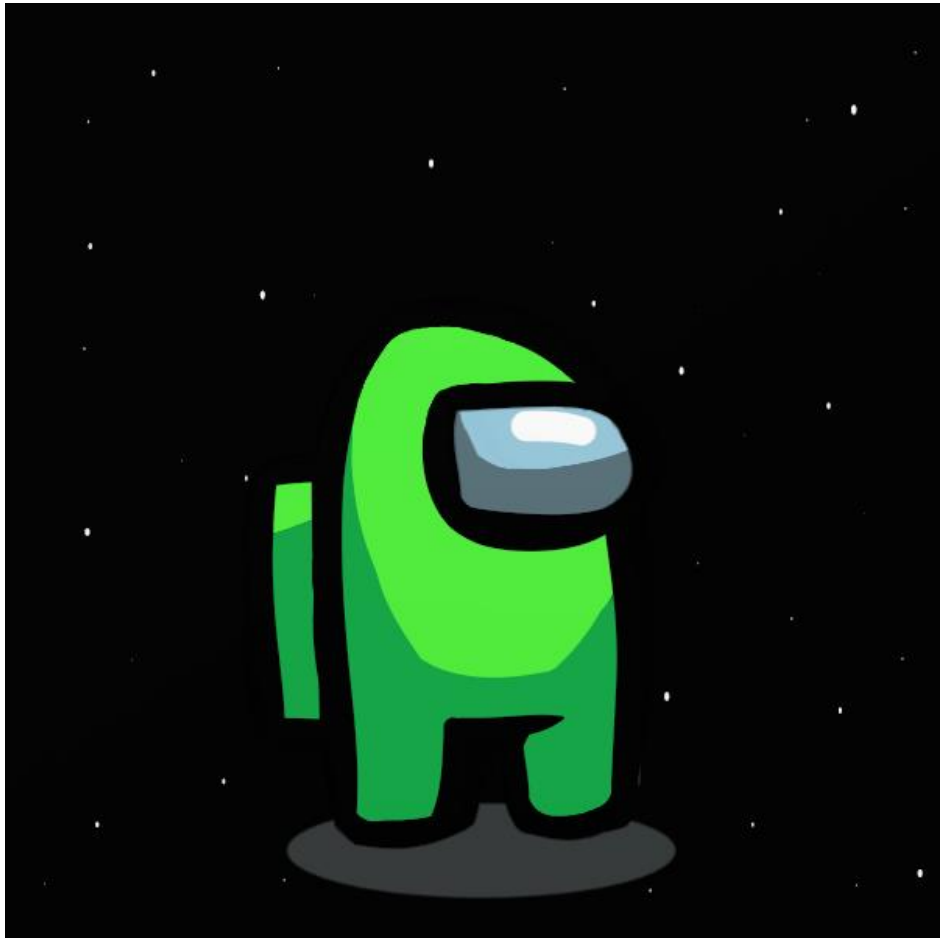

29

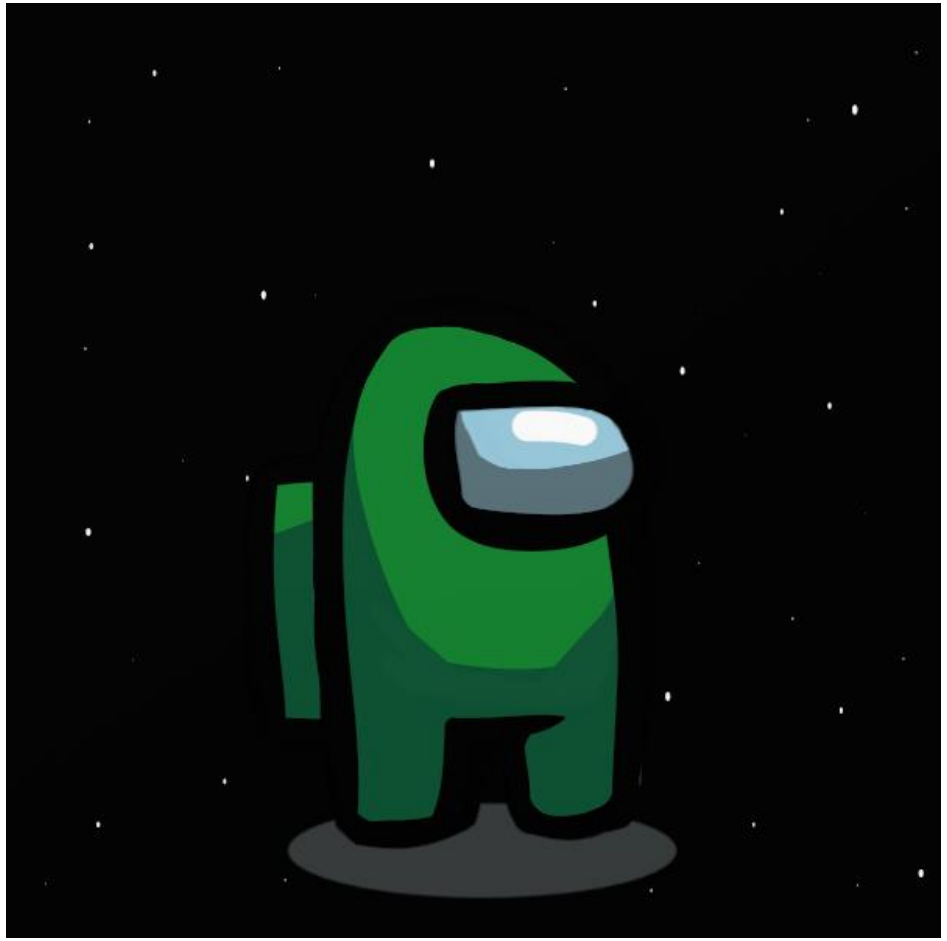

20

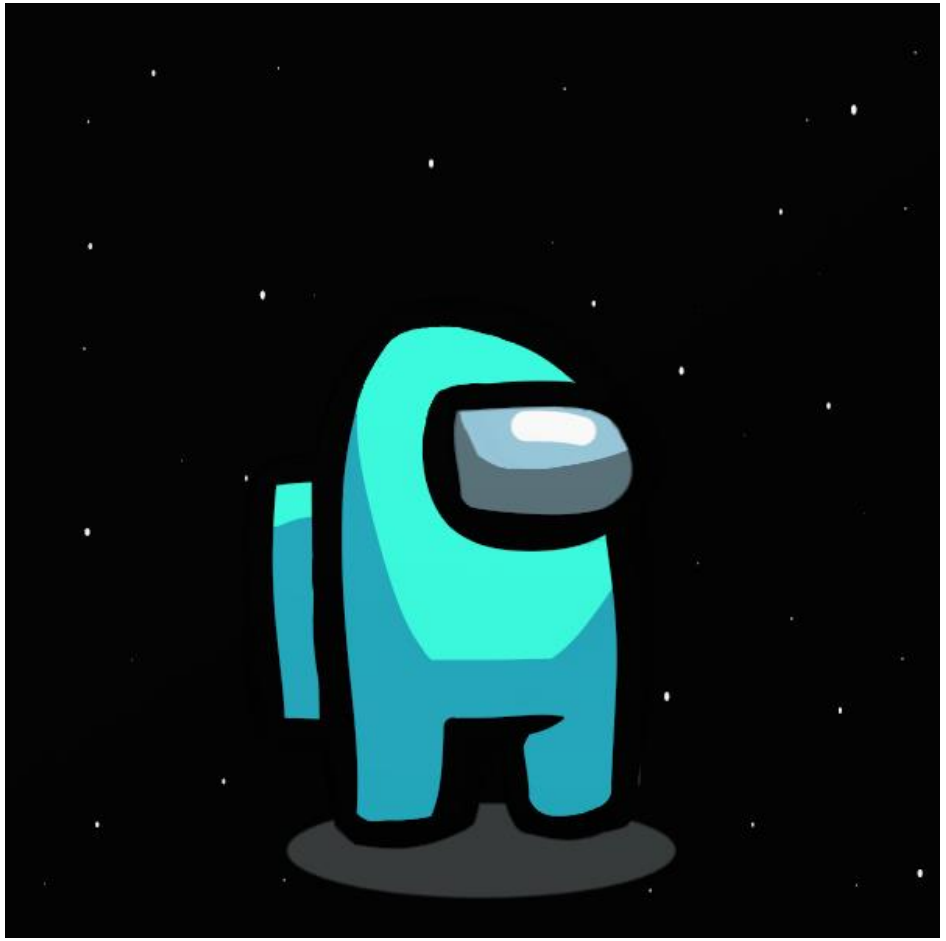

32

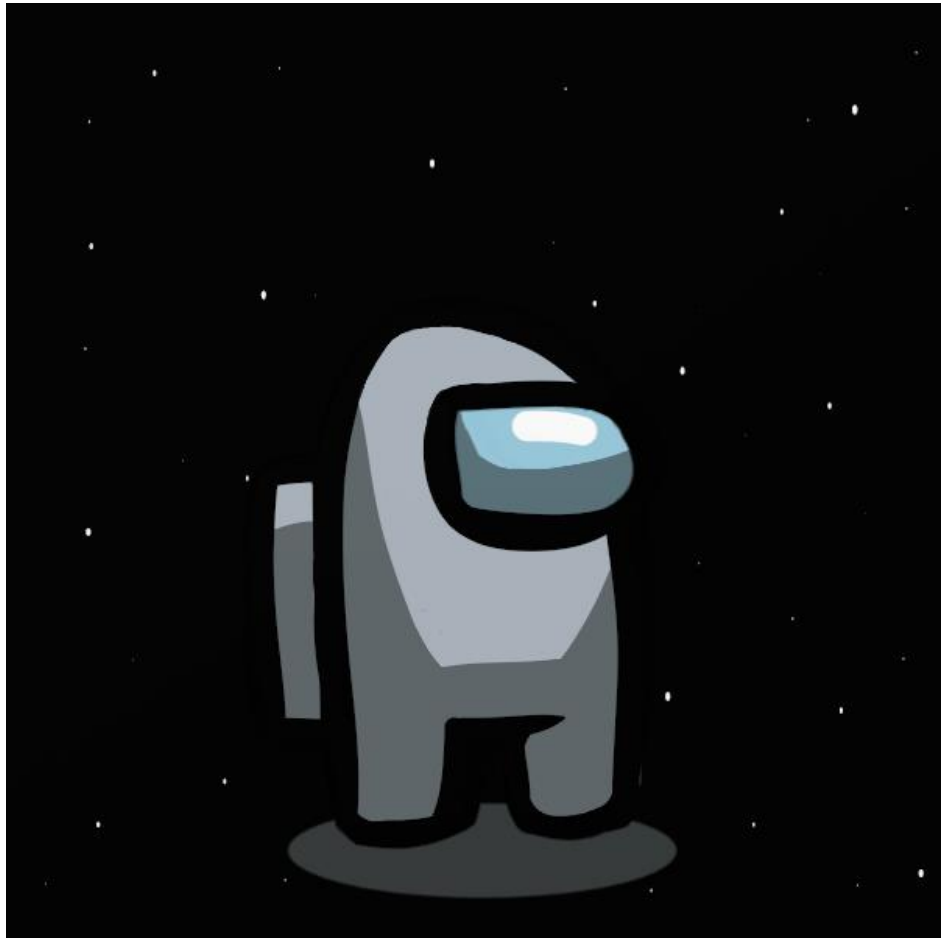

33

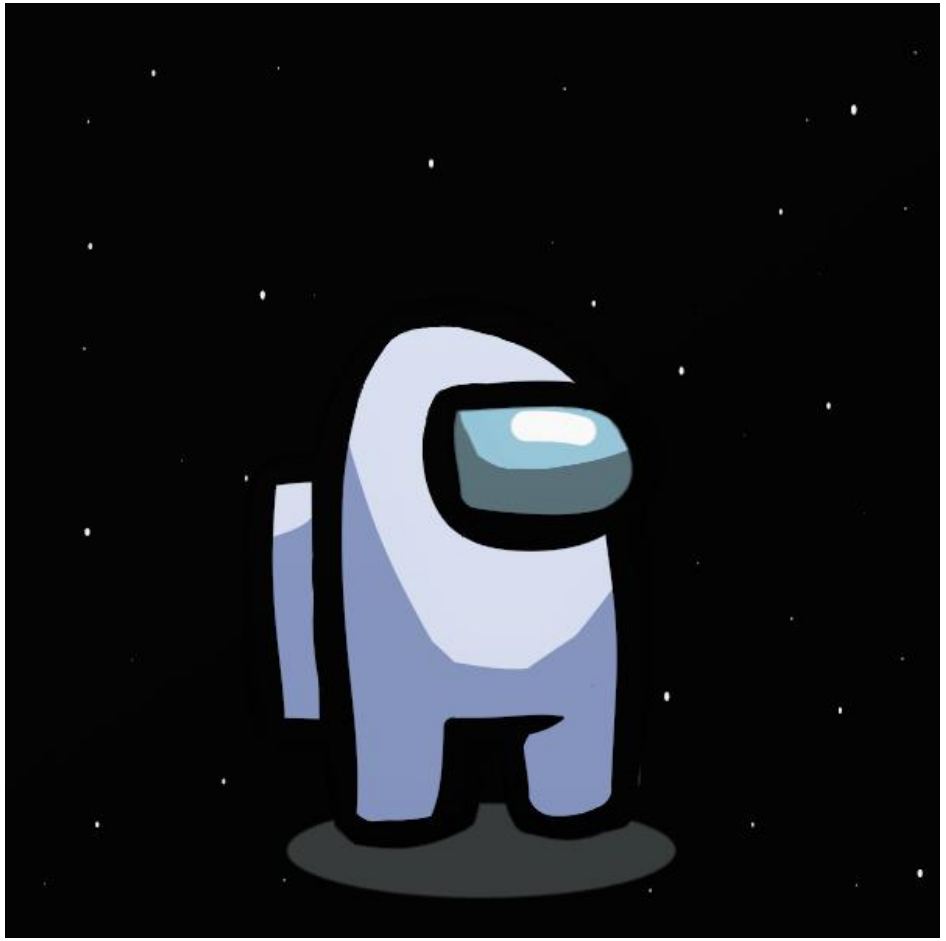

34

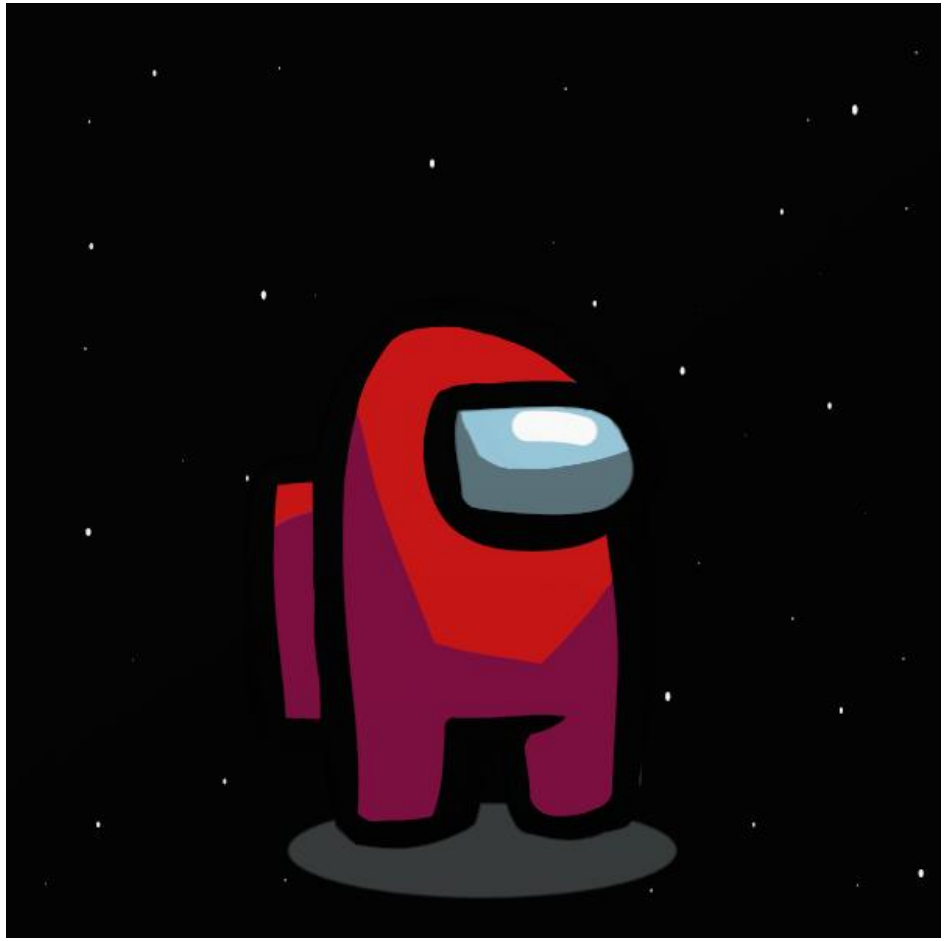

23

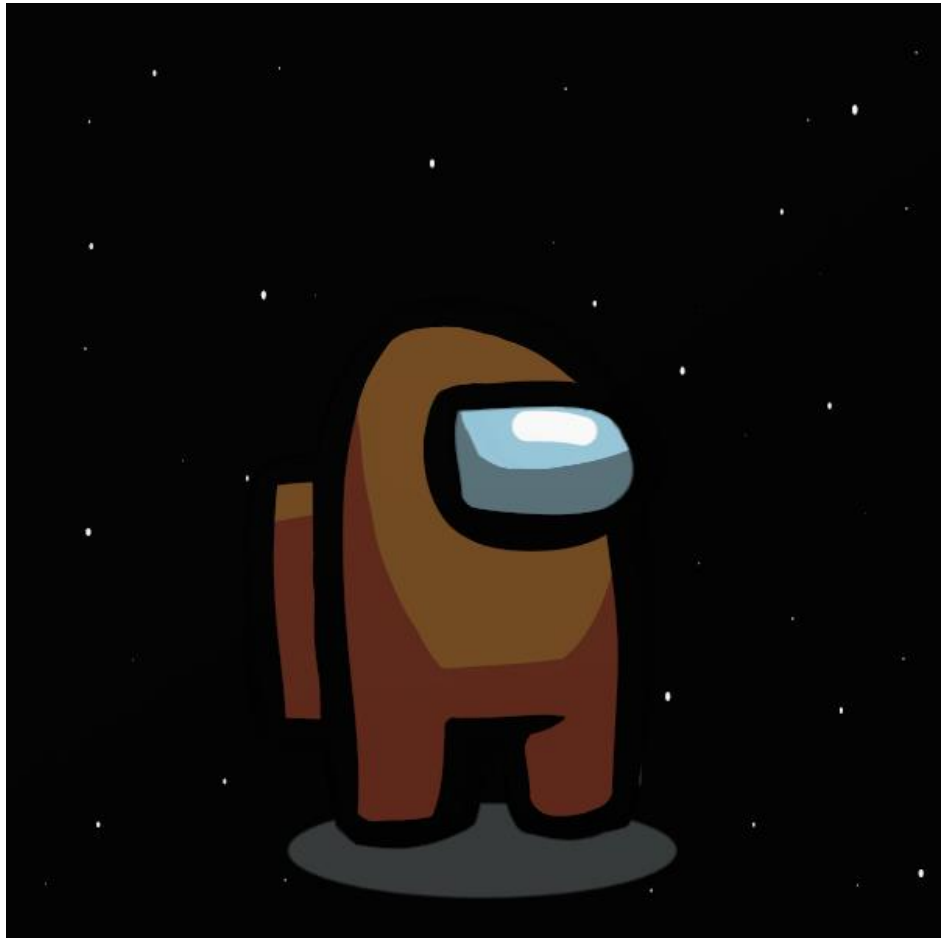

19

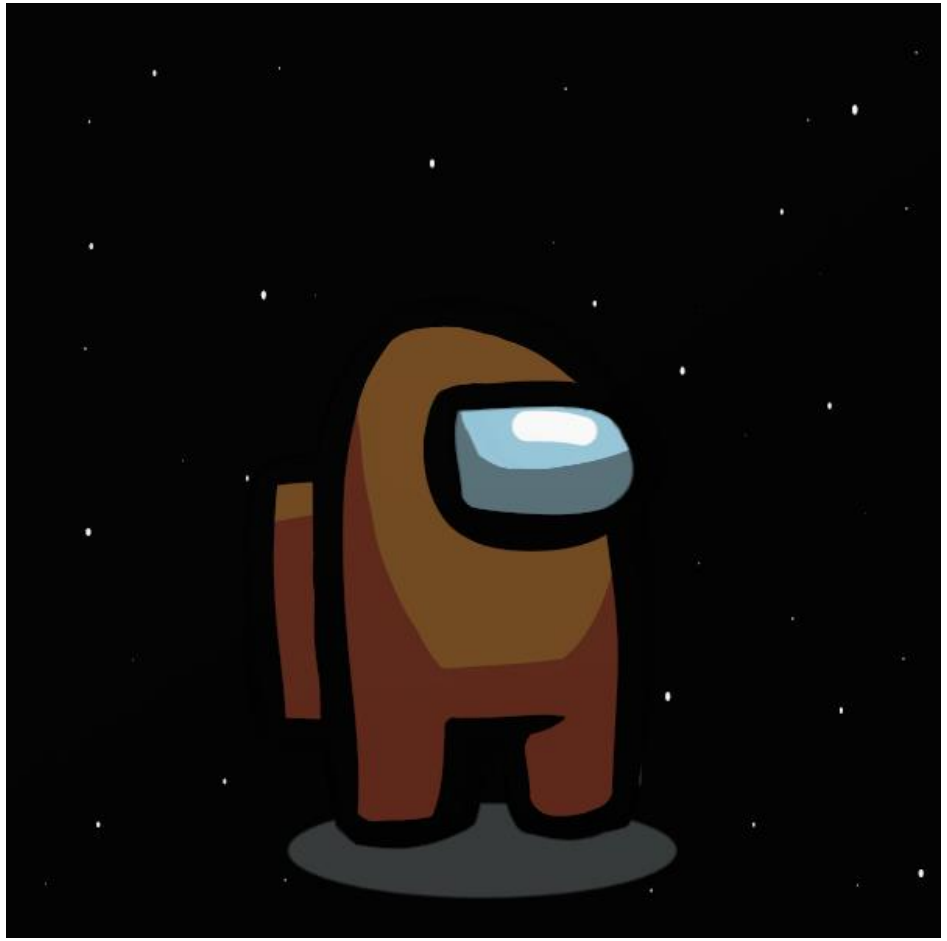

18

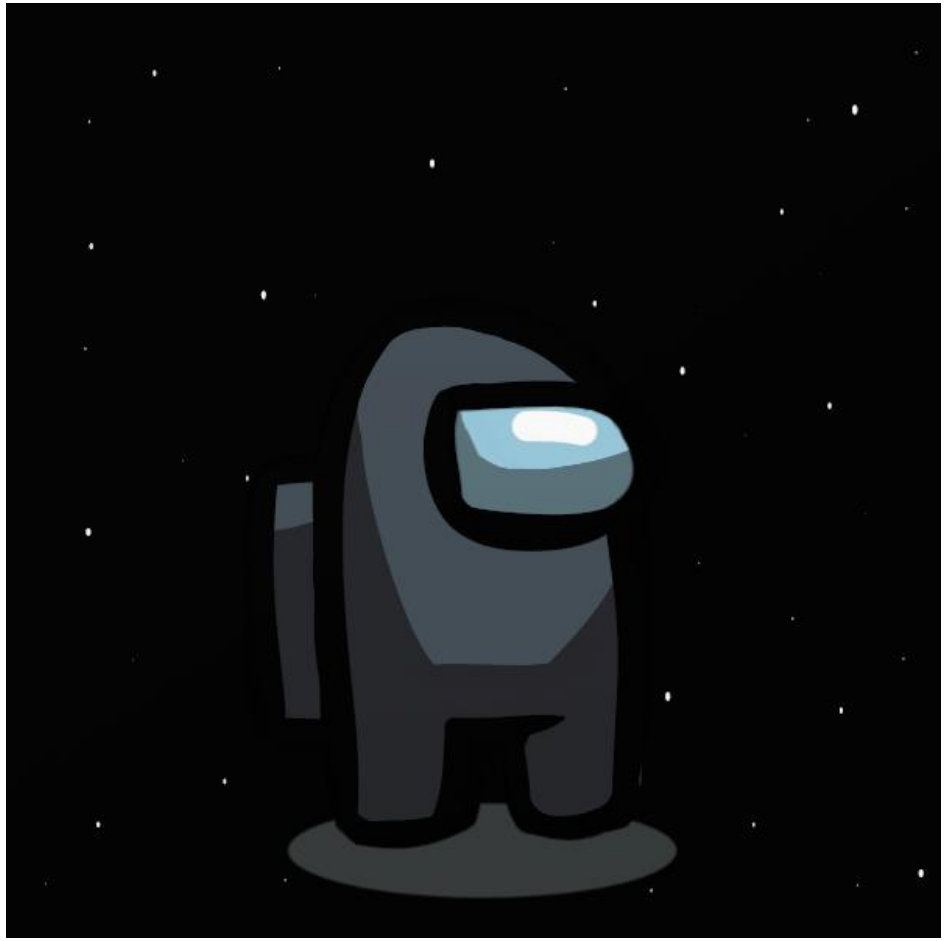

17

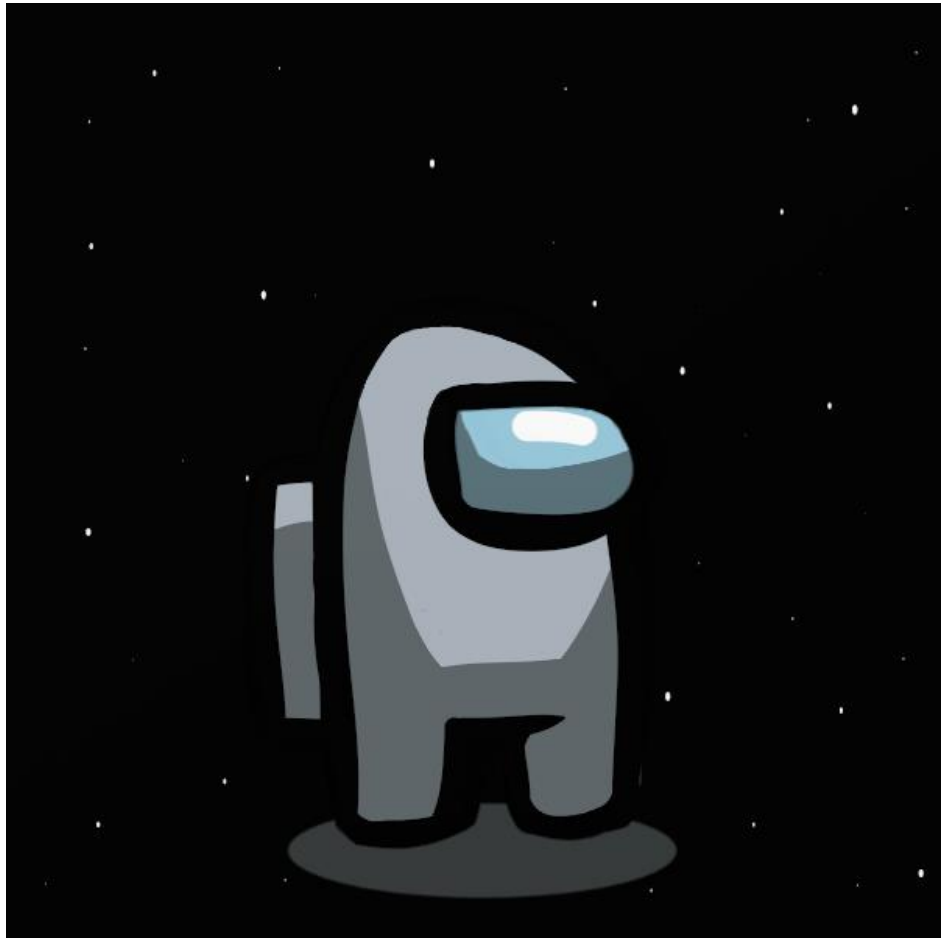

30

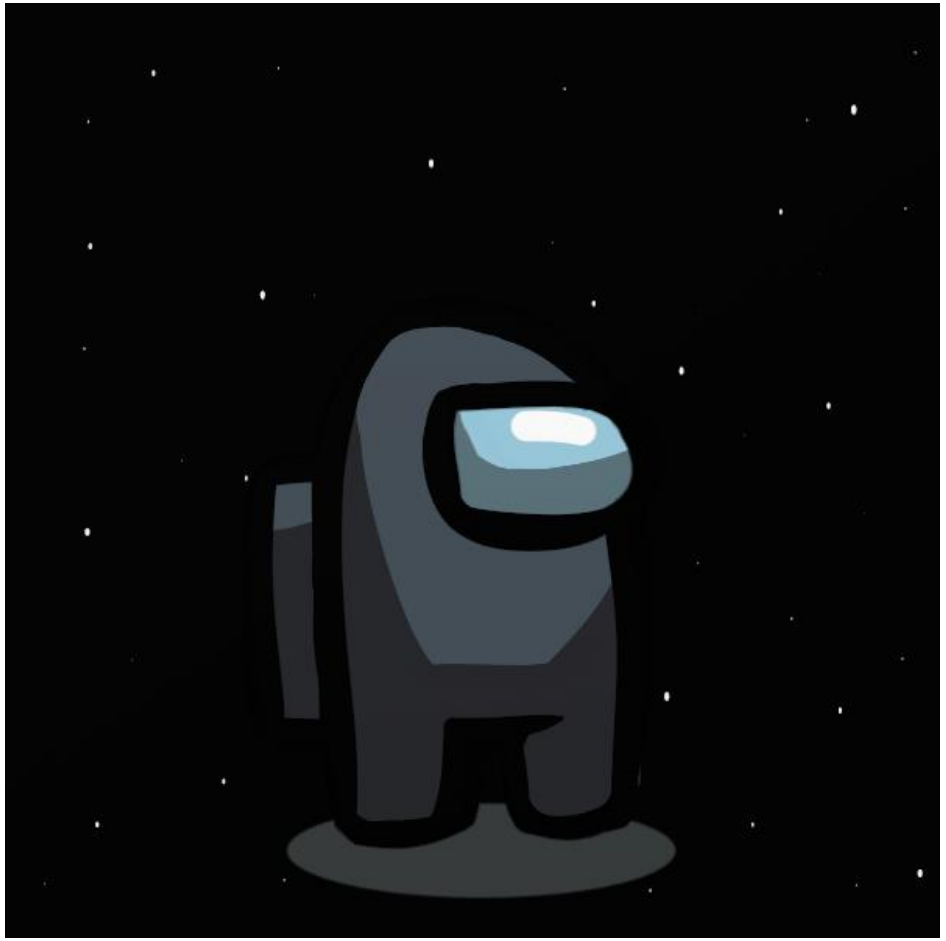

22

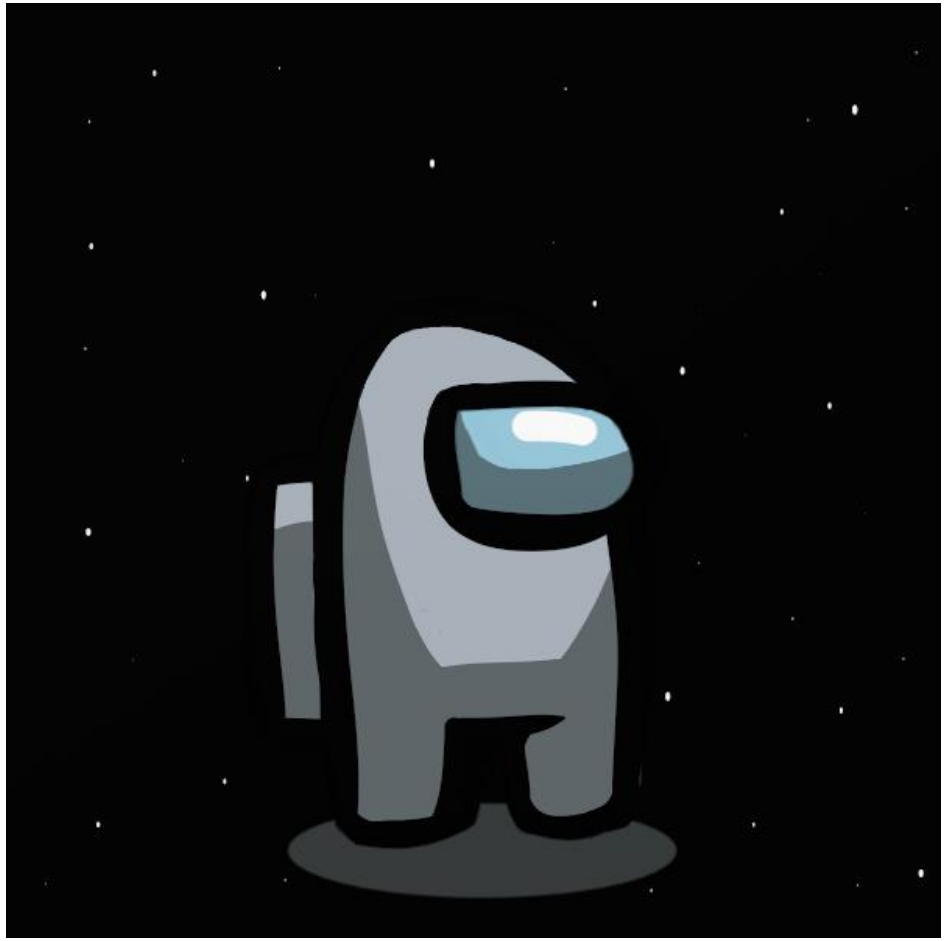

33

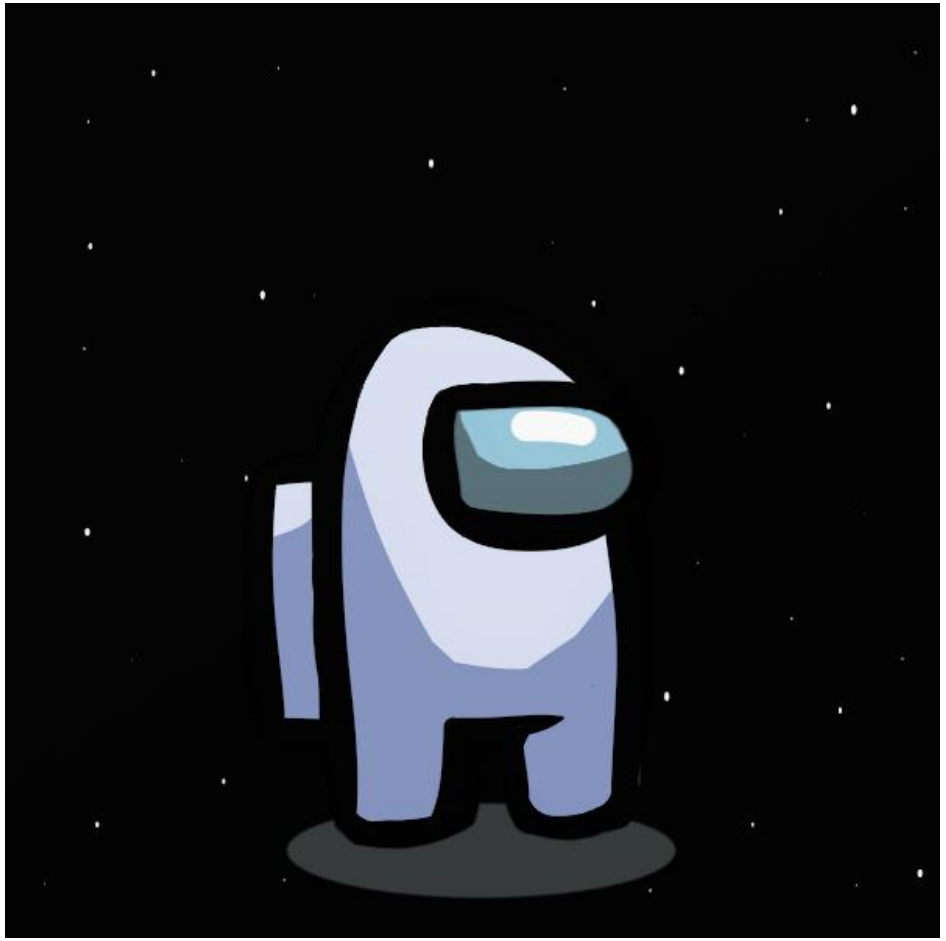

34

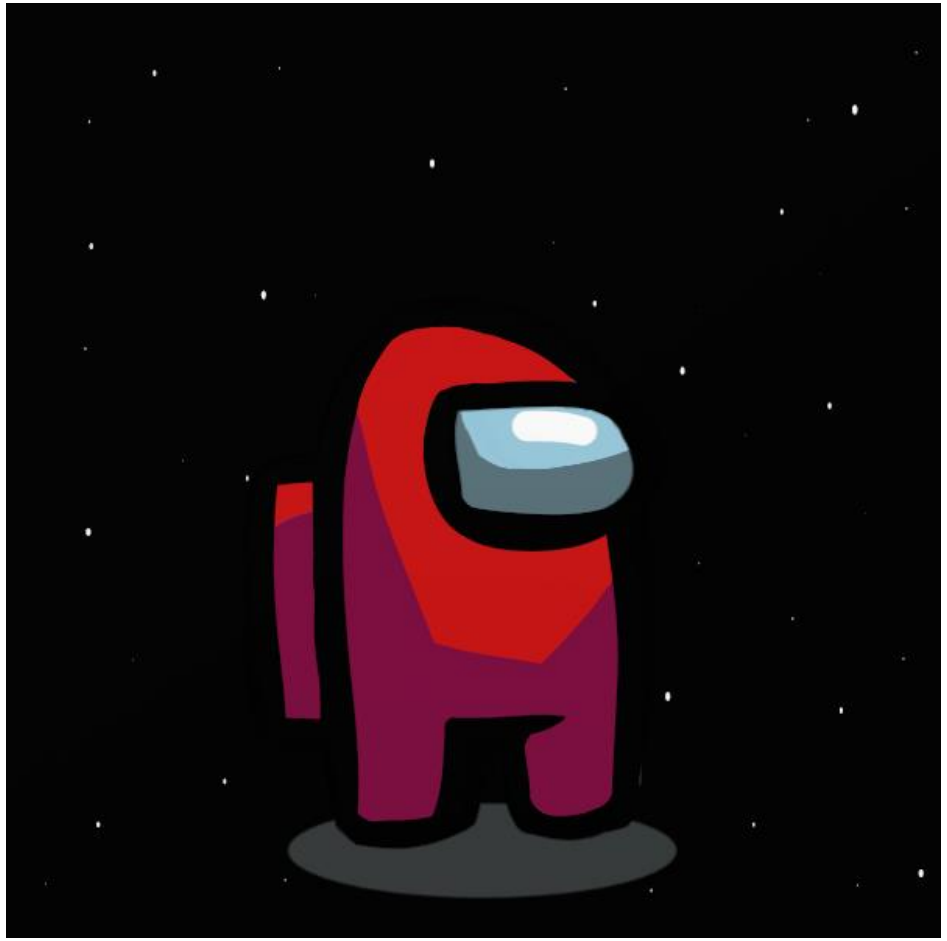

25

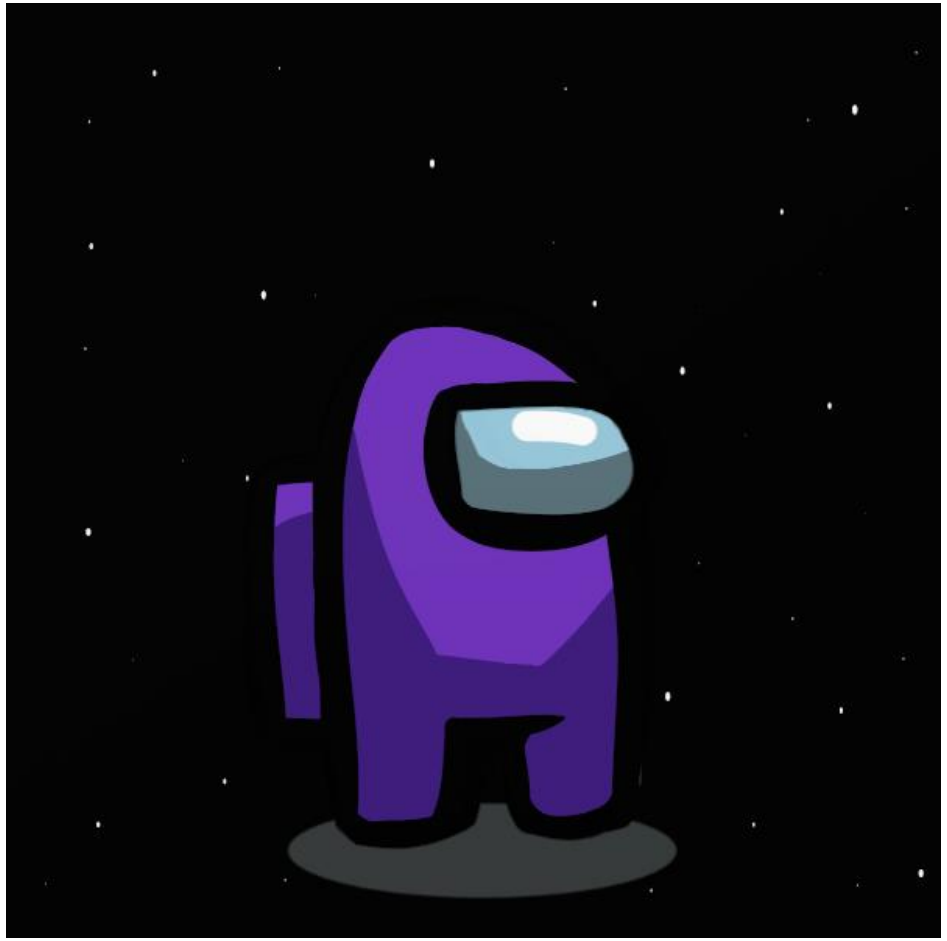

26

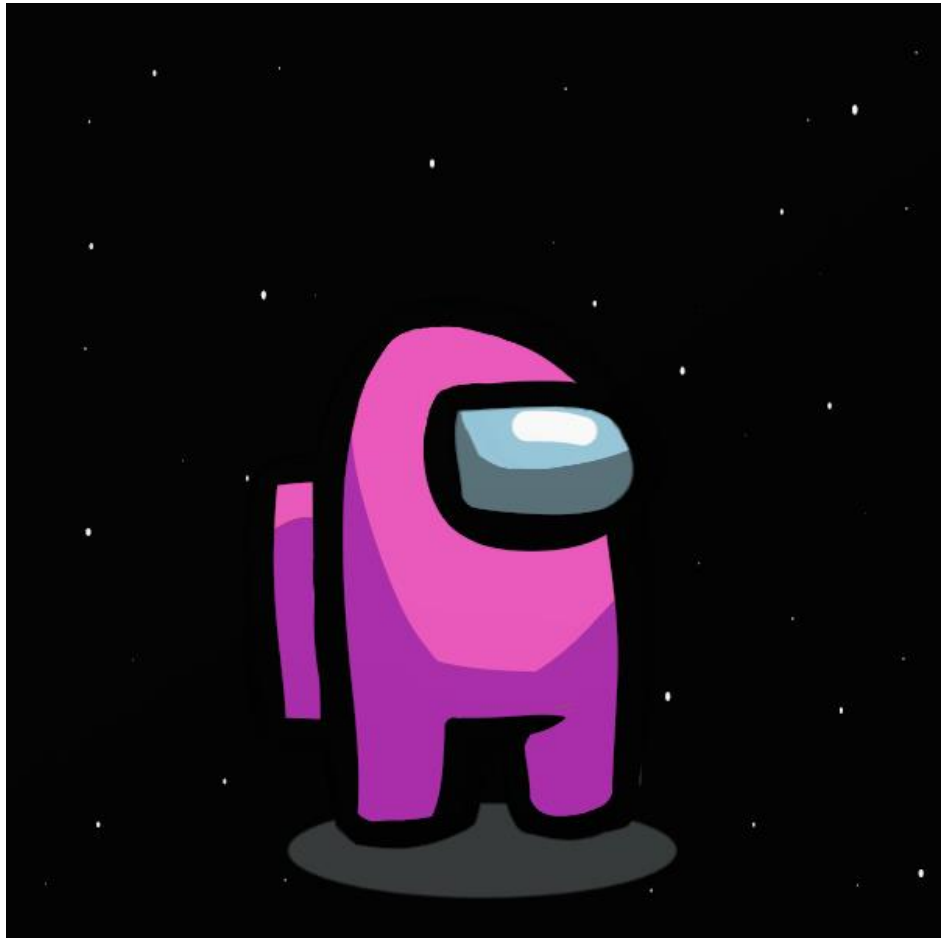